Adding with pictures

Fill in the missing numbers in the boxes.

1

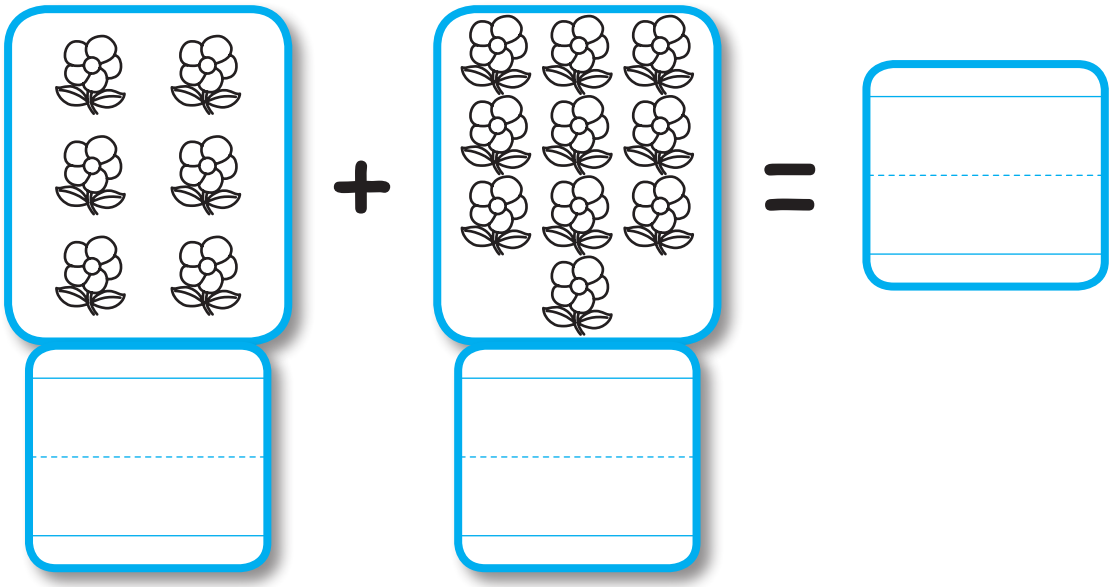

2

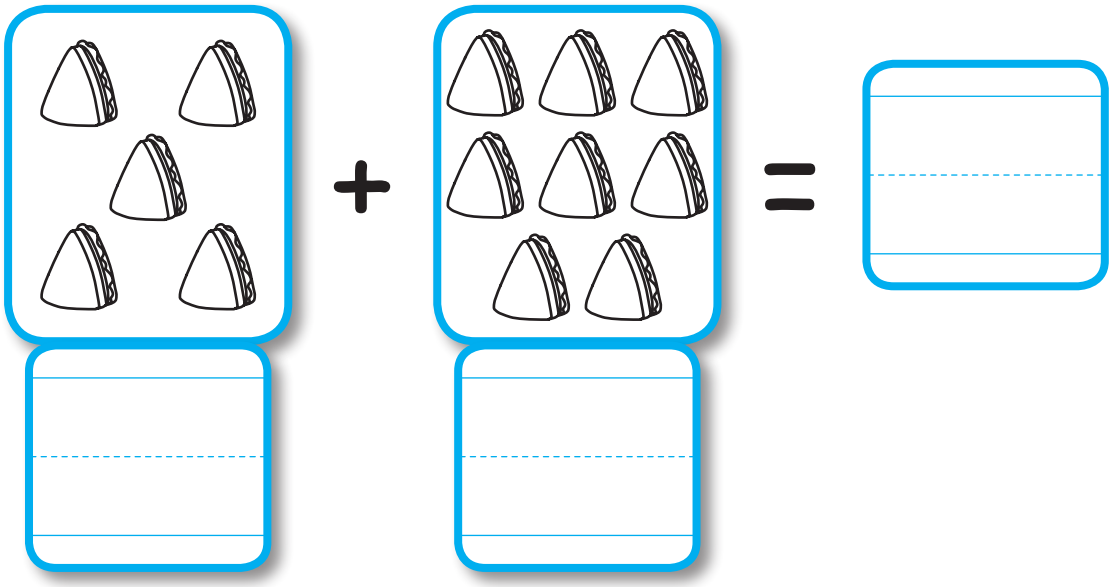

Conquer Pre-school Mathematics K2A
© Singapore Asia Publishers Pte Ltd. All rights reserved.
Reproducible for home/classroom use only.
STRICTLY NOT FOR SALE.

Fill in the missing numbers in the boxes.

3

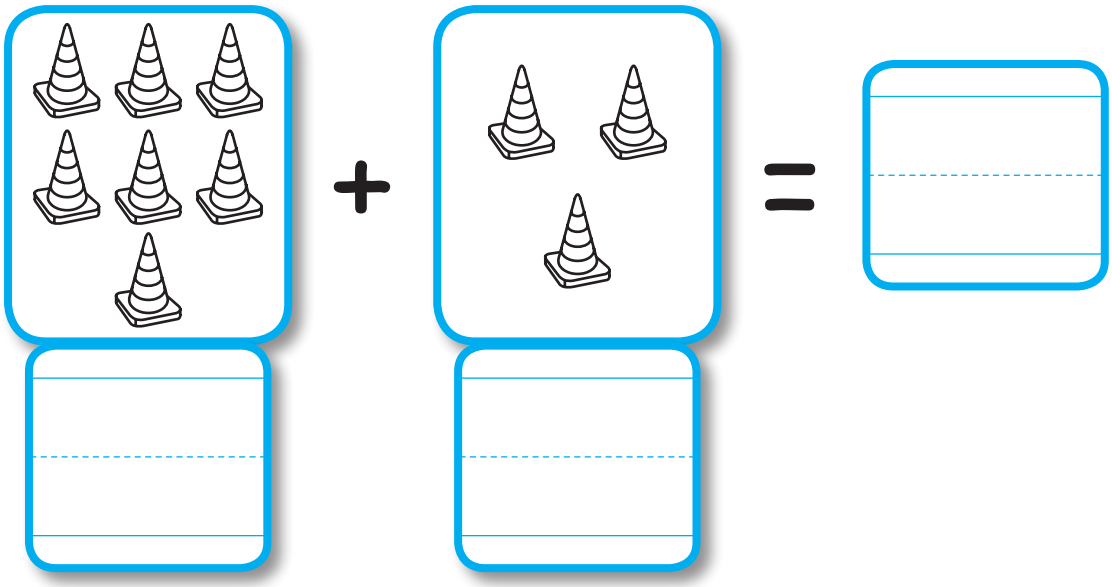

4

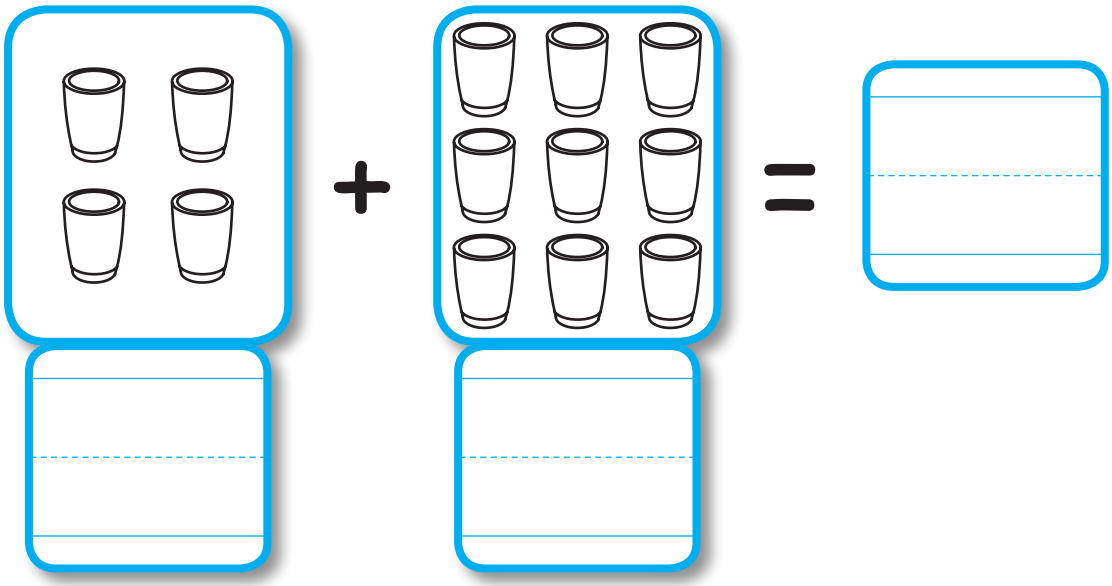

Conquer Pre-school Mathematics K2
© Singapore Asia Publishers Pte Ltd. All rights reserved.
Reproducible for home/classroom use only.
STRICTLY NOT FOR SALE.